Name _____

Date _____

Directions: Color in 2 parts and write the fraction for numbers 1-4.

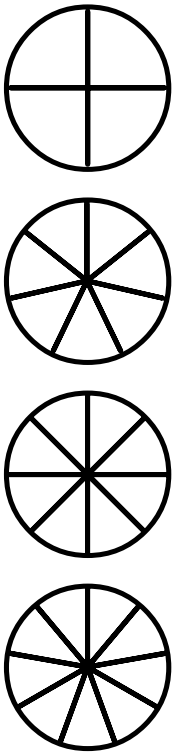

Write the fraction for the colored in parts.

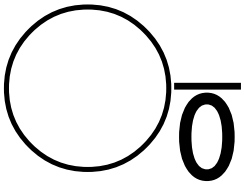

$\frac{\quad}{0}$

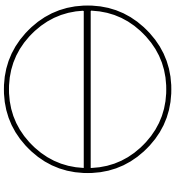

$\frac{\quad}{2}$

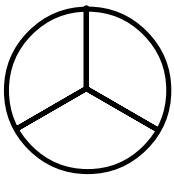

$\frac{\quad}{3}$

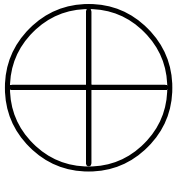

$\frac{\quad}{4}$

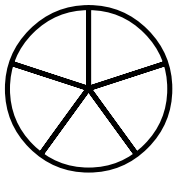

$\frac{\quad}{5}$

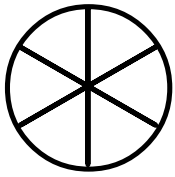

$\frac{\quad}{6}$

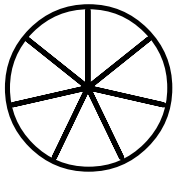

$\frac{\quad}{7}$

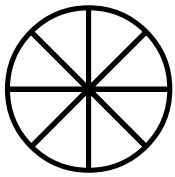

$\frac{\quad}{8}$

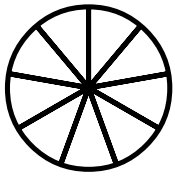

$\frac{\quad}{9}$

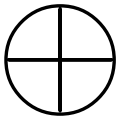

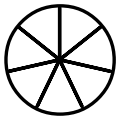

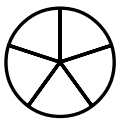

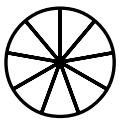

Which fraction is greater?
(Use <, > =)